6720-004 Level 2 Design and Planning the Built Environment

Version 1.0 - November 2016

Candidate	Name	Date	DD/MM/YY

1 Name **four** features of a sustainable community. (4 marks)

2 Explain the difference between a working drawing and a presentation drawing. (4 marks)

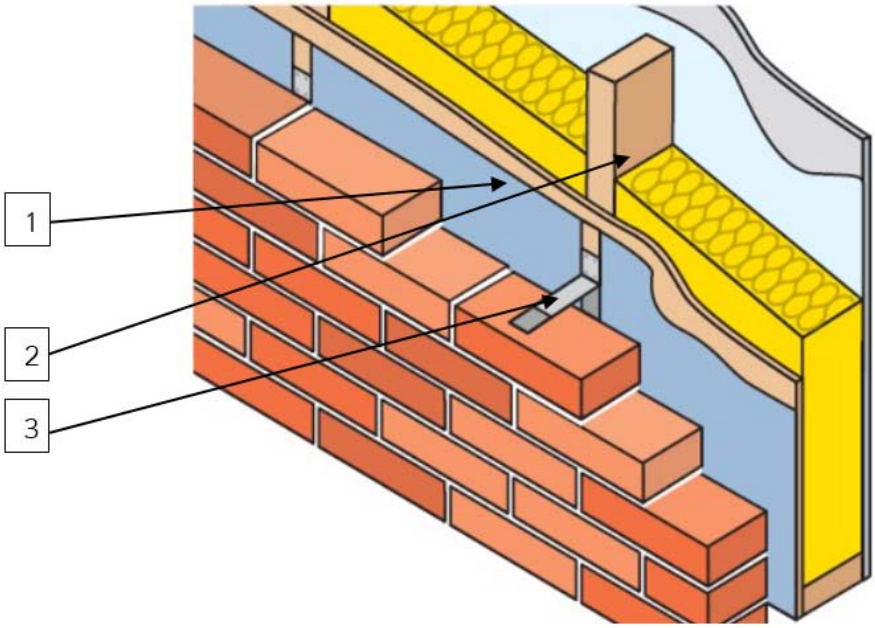

3 Referring to the image, name the materials labelled 1, 2, 3. (3 marks)

http://www.ursa-uk.co.uk/SiteCollectionImages/TF%20Wall.jpg

Responses:

1._____

2._____

3._____

4 Identify the materials below from their hatch patterns. (3 marks)

A 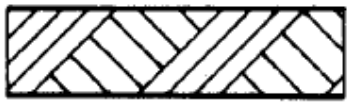

B 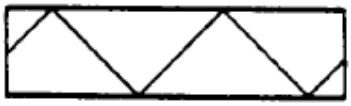

C 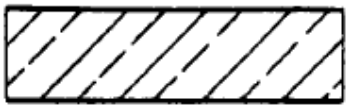

.5 Compare **two** methods of modelling a building. (6 marks)

6 Explain how **each** of the following features of the built environment contribute to social cohesion and wellbeing. (9 marks)

a) Open spaces
b) Local services
c) Safety and security

7 The table below shows four elements of a building. Complete the table.

a) Describe **two** functions of each element. (8 marks)

b) Name **two** construction materials for each element. (8 marks)

Element	Function 1	Function 2	Construction Material 1	Construction Material 2
Foundations				
Walls				
Roof				
Floor				

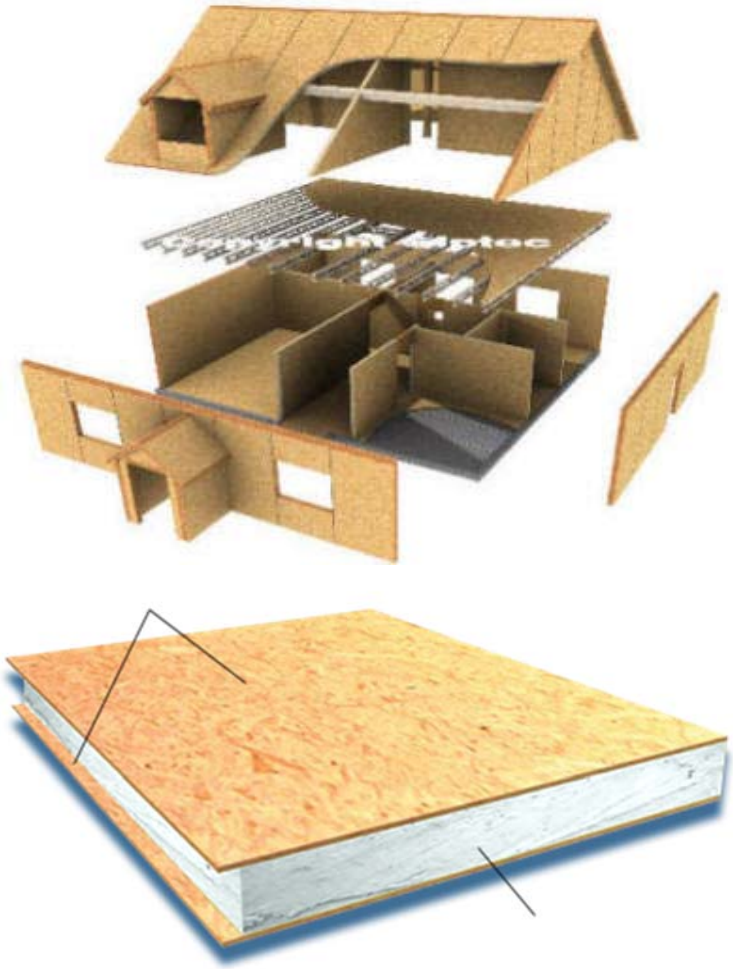

8 The image below shows a method of construction.

a) Identify this method of construction (1 mark)

b) Describe five advantages of this method of construction (5 marks)

9 A new housing development is being planned. A design company has been asked to develop designs for the scheme.

Discuss the factors that impact on the design process. (9 marks)